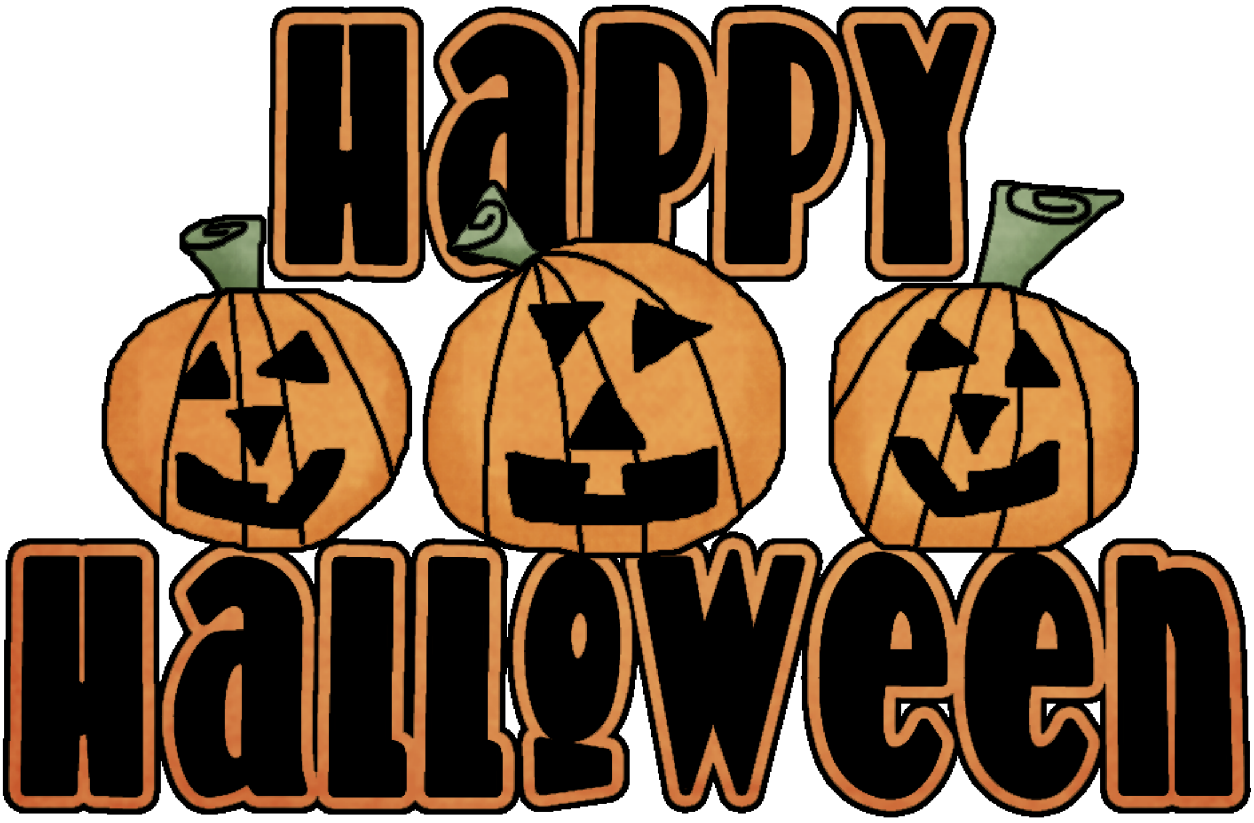

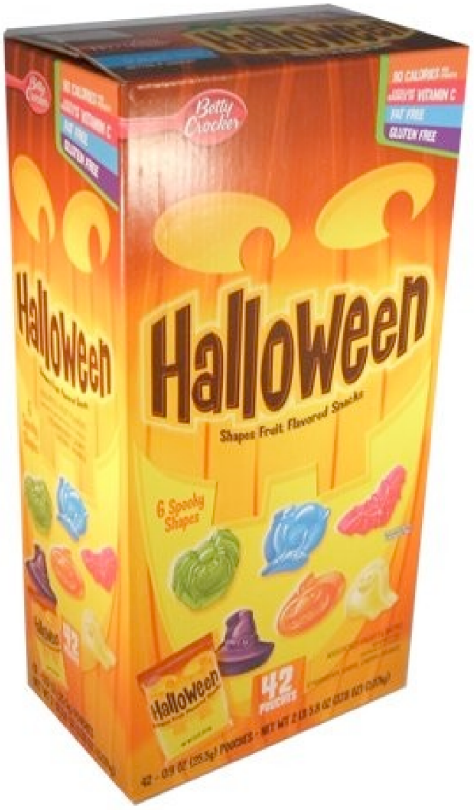

Purchase enough Betty Crocker Halloween fruit snacks and find 30 minutes of class time... Make a couple copies and you'll have yourself a fun little math review for your students during the Halloween holiday.

I purchased mine at Sam's Club

Name _____ Date _____

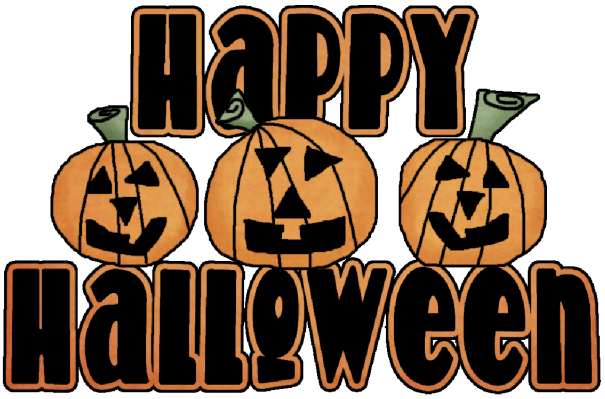

Estimate how many fruit snacks you have in your bag?

2 5 10 30

Open your bag and count how many snacks are inside.

_____ fruit snacks

Sort your fruit snacks by Halloween characters.

Write a tally mark for each fruit snack.

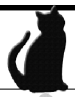	
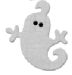	
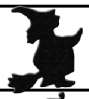	
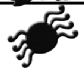	
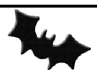	
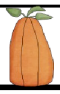	

Complete the bar graph below using your data.

5	5	5	5	5	5
4	4	4	4	4	4
3	3	3	3	3	3
2	2	2	2	2	2
1	1	1	1	1	1
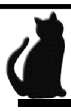	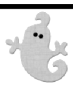	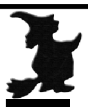	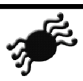	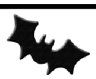	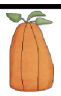

Complete the line graph below using your data.

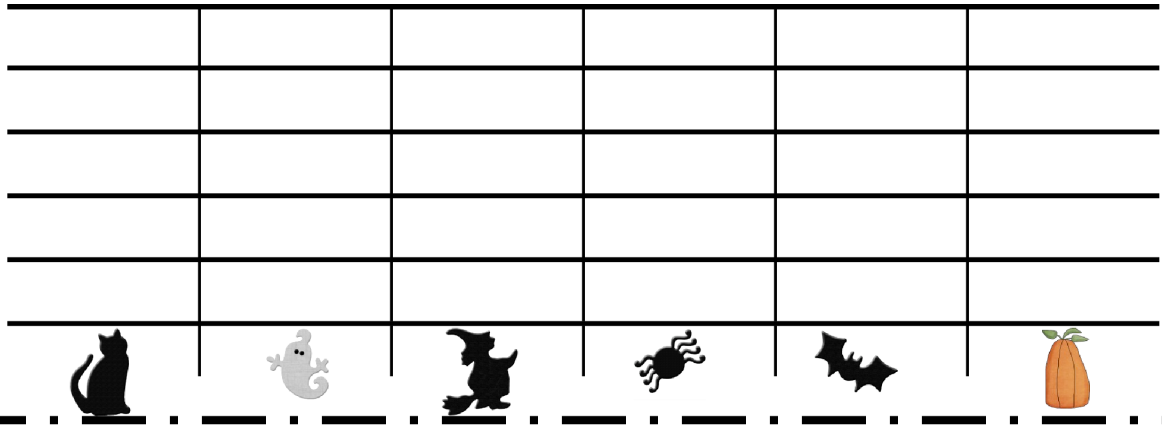

Create a pictograph using your data.

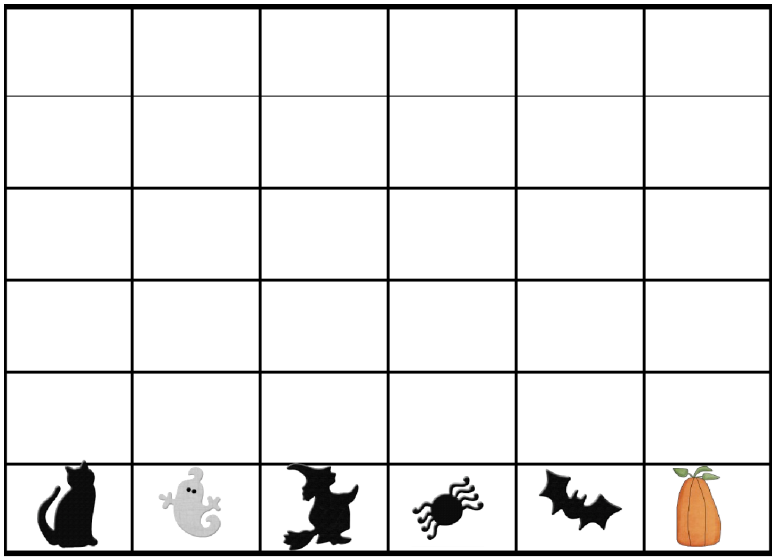

Choose 8 fruit snacks to use in your pie graph.

Key 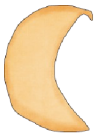 =

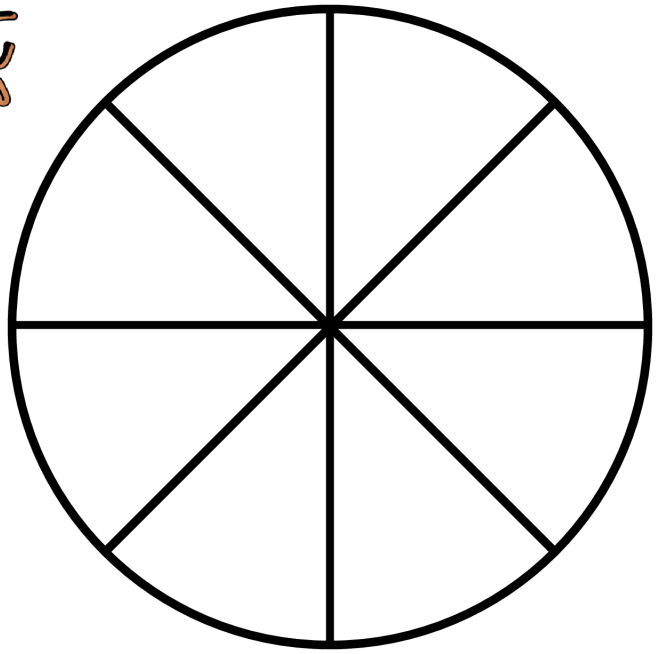

Fright NIGHT

Complete the pie graph using your data.

Color

	Black
	White
	Green
	Purple
	Brown
	Orange